Measuring lengths using a ruler

Grade 1 Measurement Worksheet

Measure the following objects using the ruler provided.

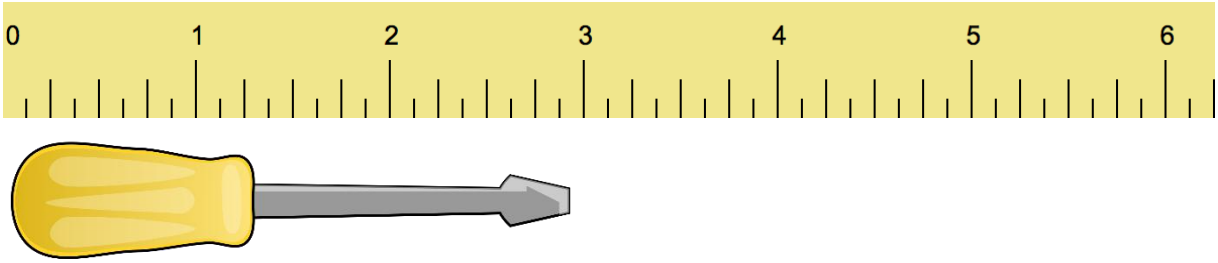

Length: _____ inches

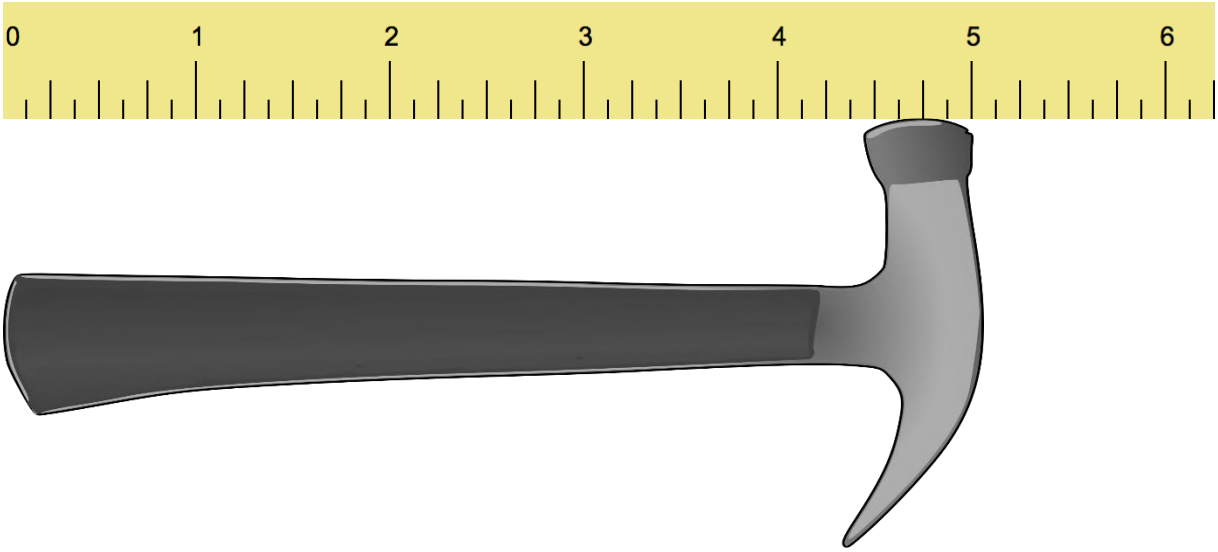

Length: _____ inches

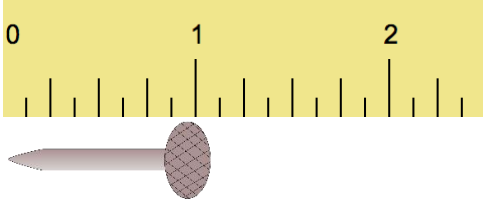

Length: _____ inches

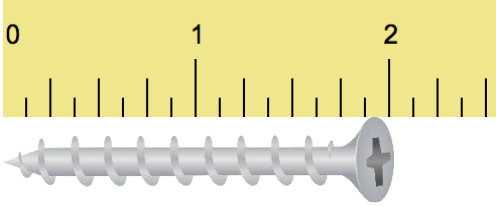

Length: _____ inches

Answers

Screwdriver :	3 inches
Hammer:	5 inches
Nail:	1 inches
Screw:	2 inches